Count the amount of money.

£ = 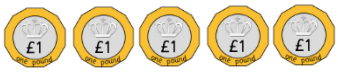

£ = 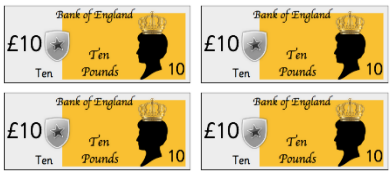

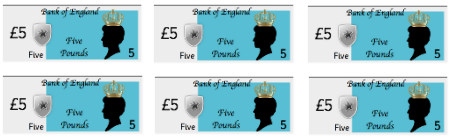 = £

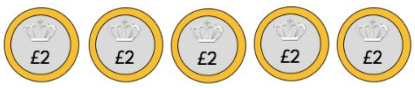 = £

£ = 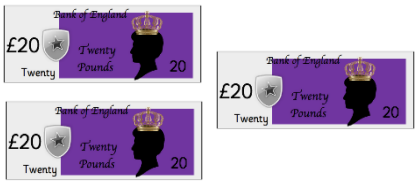

£ = 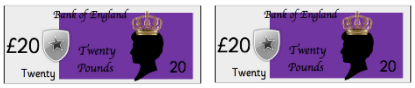

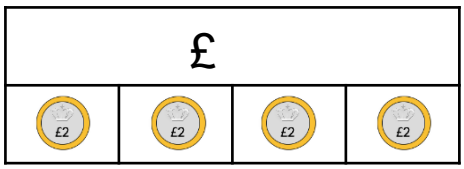

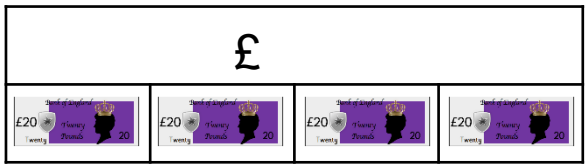

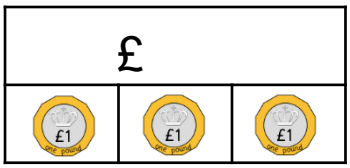

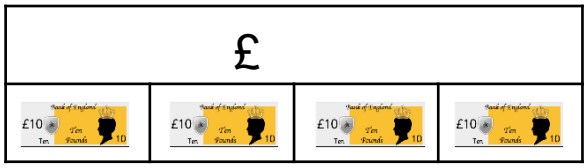

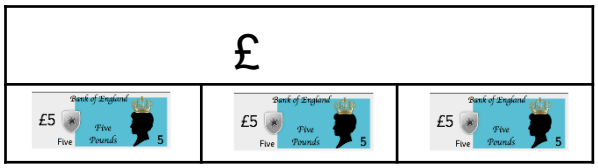

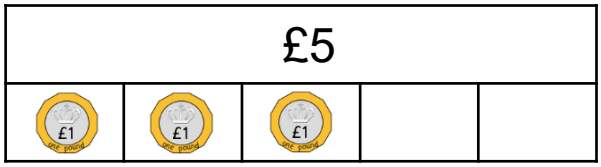

Complete the bar models.

Count the amount of money.

£ = 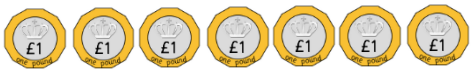

£ = 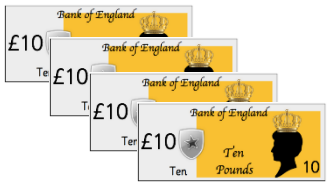

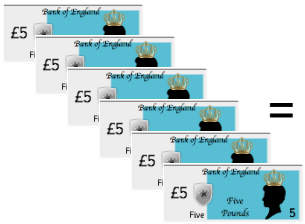 = £

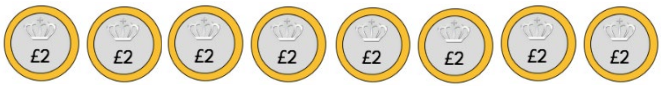 = £

£ = 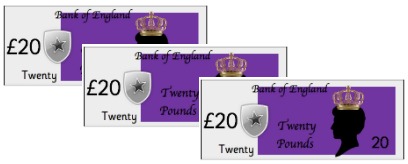

£ = 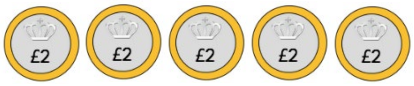

Complete the bar models.

£					
£2	£2	£2	£2	£2	£2

£			
£20	£20	£20	£20

£10				
£2	£2			

£60		
£20		

£50				

£5				

Count the amount of money.

£ = 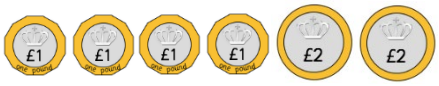

£ = 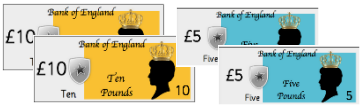

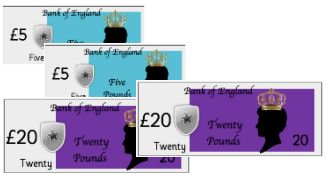

= £

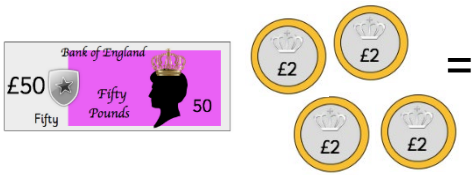

= £

£ = 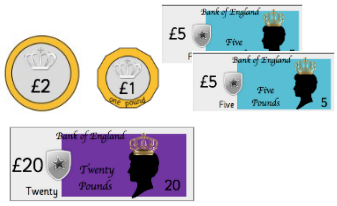

£ = 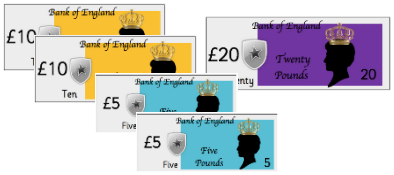

Complete the bar models.

£12					

£15		

£50				

£60		

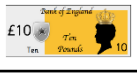	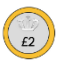	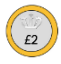

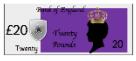	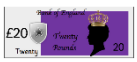	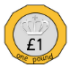	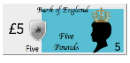

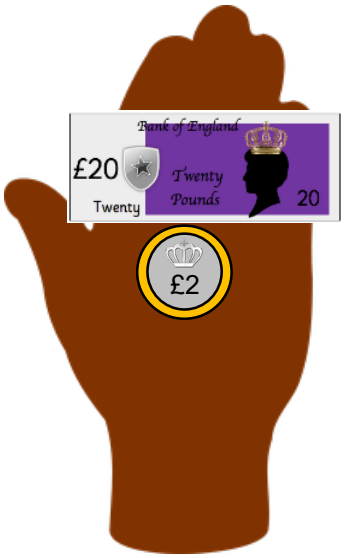

Malachi thinks he has £21.

Is he correct?
Explain your answer.

Explain the mistake.

£1, £2, £3, £4, £8, £6, £7

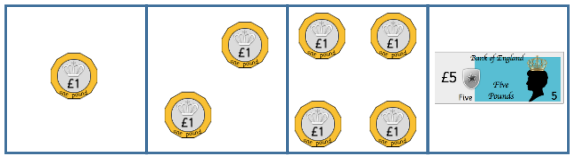

Explain the mistake.

Count Money – Pounds ☆ Reasoning & Problem Solving 2

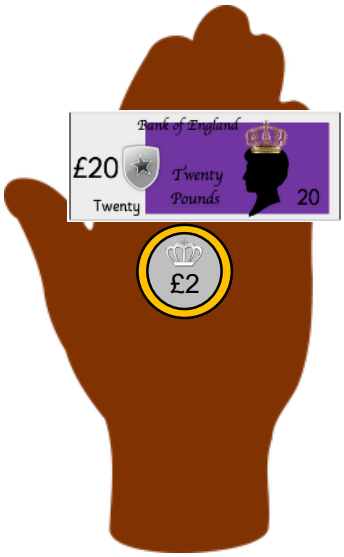

Malachi thinks he has £21.

Is he correct?
Explain your answer.

Explain the mistake.

£1, £2, £3, £4, £8, £6, £7

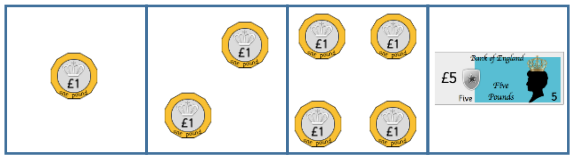

Explain the mistake.

masterthecurriculum.co.uk

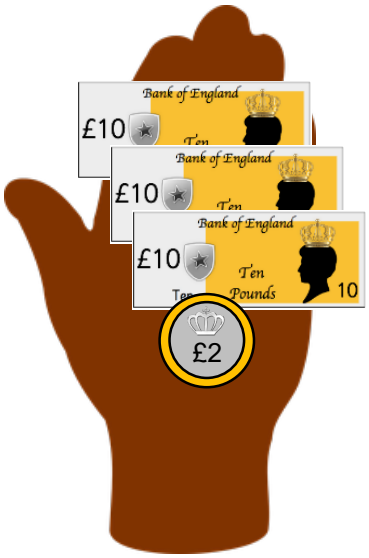

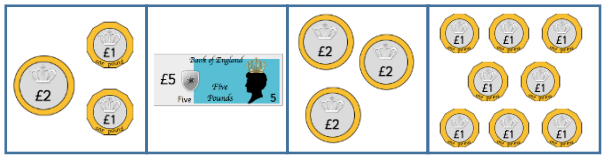

Malachi thinks he has £31.

Is he correct?
Explain your answer.

Explain the mistake.

£2, £4, £6, £9, £10, £12

Explain the mistake.

Count Money – Pounds ☆☆ Reasoning & Problem Solving 2

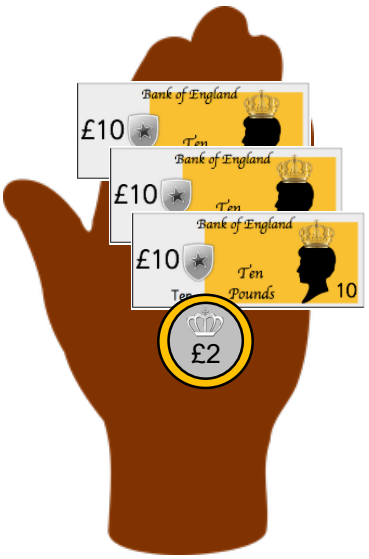

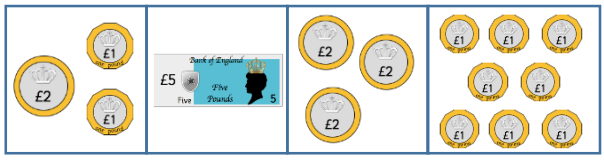

Malachi thinks he has £31.

Is he correct?
Explain your answer.

Explain the mistake.

£2, £4, £6, £9, £10, £12

Explain the mistake.

masterthecurriculum.co.uk

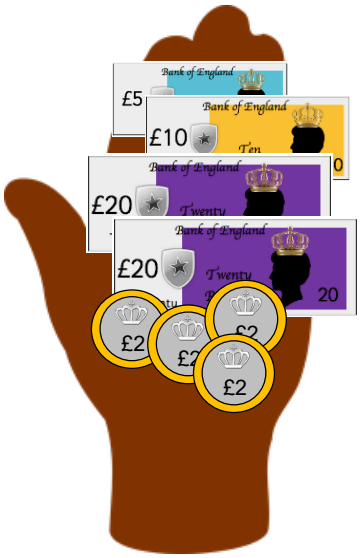

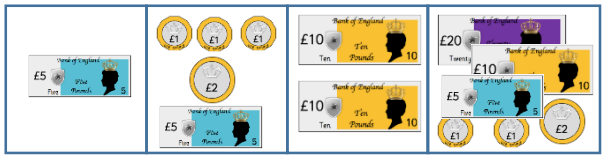

Malachi thinks he has £59.

Is he correct?
Explain your answer.

Explain the mistake.

£3, £6, £9, £12, £16, £18

Explain the mistake.

Count Money – Pounds ☆☆☆ Reasoning & Problem Solving 2

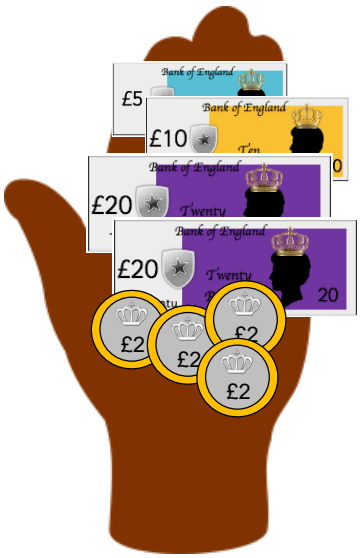

Malachi thinks he has £59.

Is he correct?
Explain your answer.

Explain the mistake.

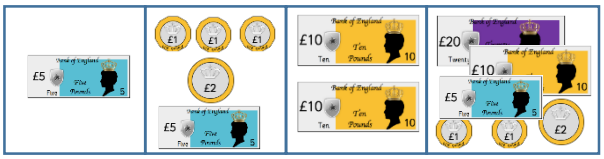

£3, £6, £9, £12, £16, £18

Explain the mistake.

masterthecurriculum.co.uk